Six Ducks in a Pond

Jim's Dog, Sniff (Page 125)

1. Jim's pet dog is called _____.

2. What does Jim's pet dog have on her back and legs?

   _____

3. Could Sniff do any tricks? Yes/No

4. Why did Jim's mom need his help?
   a. Sniff is on a cliff, and she won't come back.
   b. Flip, the cat is on a cliff, and he won't come back.
   c. Sniff and Flip will not be pals.

5. How did Jim help?
   a. He got Sniff to get to know Flip's smell, and smell his tracks.
   b. He took Flip to look for Sniff.
   c. He went to look for Sniff and Flip.

6. Label the sentences below (1-4) in the correct order.
   ____ Jim lifts Flip out.
   ____ Sniff got to some cat tracks.
   ____ Sniff found Flip.
   ____ Flip was in a crack next to a big rock, and his leg was stuck in the crack.

7.

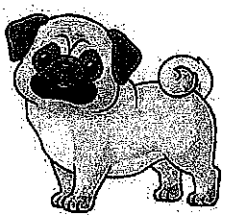

What did Sniff get when they went back home?

   _____

Six Ducks in a Pond

The Grill (Page 130)

1.

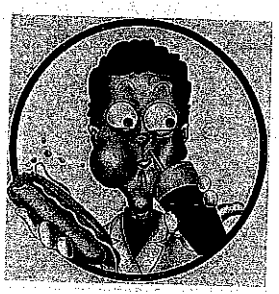

Where is the hotdog grill?
   a. At school.
   b. At the park.
   c. At the end of the block.

2. Who runs the grill?

   _____

3. He has his snack in how many gulps?

   _____

Six Ducks in a Pond

Camp Six-by-Six (Page 132)

1. Why could Lizz Glass go to camp?

   _____

2. Why could the twins not go to camp?
   a. Lizz is mad.
   b. They are six years old.
   c. Mrs. Black is mad.

3. List 3 things Lizz did at the camp.
   a._____
   b._____
   c._____

4. Why were Fran and Sam sad?
   a. Lizz has fun at the camp, and they could not have fun.
   b. Lizz would not let them come to camp.
   c. Mum would not let them go to camp with Lizz.

5. Mom, Fran and Sam put_____ in stacks by the _____. They put bags of _____ on top of the _____. They built a _____.

6. The pond began to get big/small, so the twins and their pals could _____.

7. What was Fran and Sam's camp called?

   _____

8. It was called this because Sam and Fran are _____.

Six Ducks in a Pond

The Elf Gets Help (Page 137)

1. Who were going up a hill?

   _____

2. Why did Nick want to go back?
   a. His legs are stiff.
   b. There is an odd crack on the hill.
   c. Nell does not want to go to the top of the hill.

3. What slid out from the crack in the hill?

   _____

4. What was he wearing?
   a. A black top and pants.
   b. A black vest and a cap.
   c. A black cap, vest, and pants.

5. Nick and Nell cannot help because
   a. the elf does not want their help.
   b. the elf forgot why he needs help.
   c. the elf ran away.

6. What did Nick and Nell give the elf?
   a. Some milk, a bun, and some plums.
   b. Some milk and a bun.
   c. Some plums.

7. The elf had a fat neck because he had _____.

8.

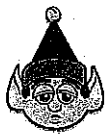

Did Nick and Nell go to the top of the hill? Yes/No

Name: _____ Date: _____

TELLING THE TIME - HALF PAST

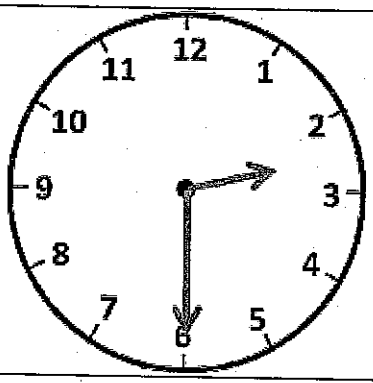	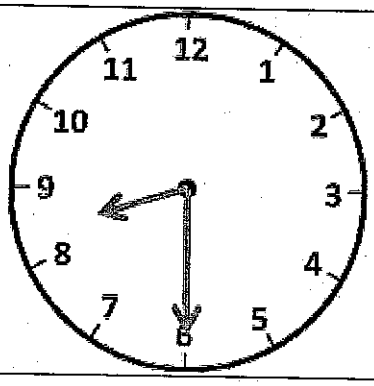	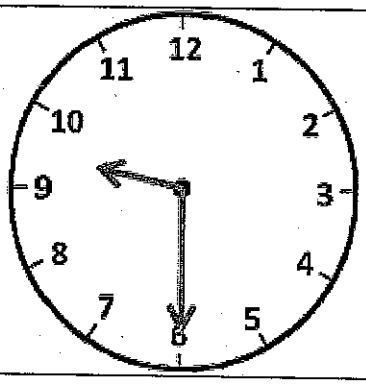
Half past 2	:	:
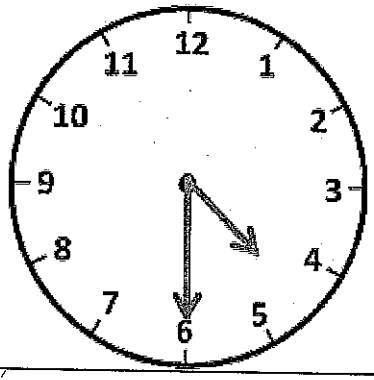	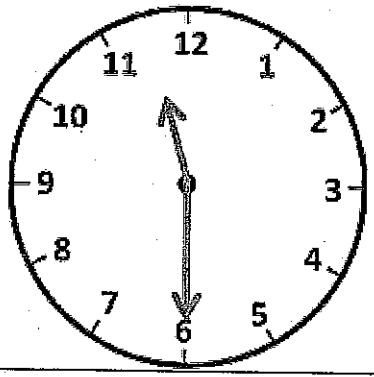	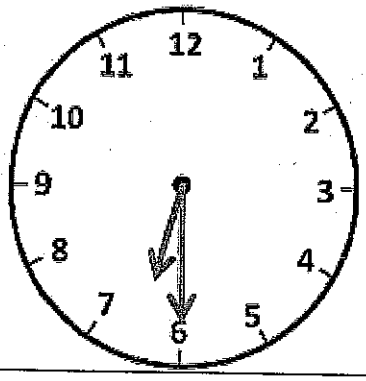
:	Half past _____	Half past _____

NAME: _____ DATE: _____

TELLING TIME - HALF PAST WORKSHEET

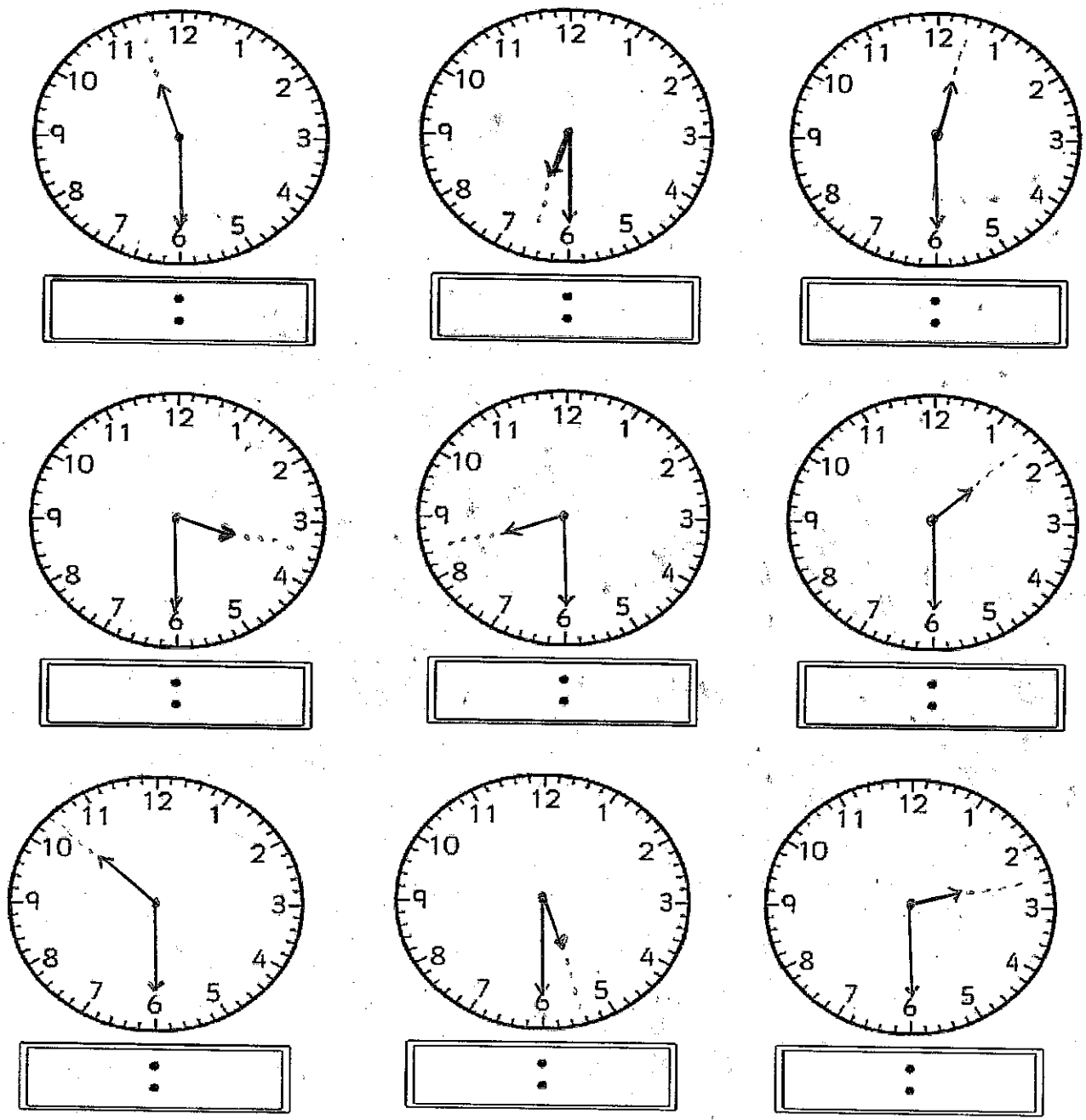

Name _____

LESSON 19.4

Half-Hour

Use a 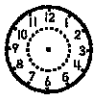 . Write the time.

1. Mel's favorite TV show starts at 7:30. It lasts half an hour. What time does it end?

   8:00

2. Sunny's dance class starts at 4:30. It lasts one hour. What time does it end?

   _____

Draw the hour and the minute hands.

3.

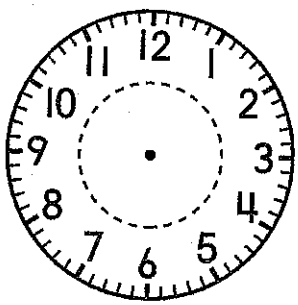

Cathy's music lesson begins at 3:00. It lasts one hour. Show the time it ends.

4.

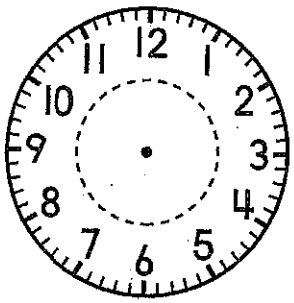

Barb starts to play a game at 10:00. It lasts 30 minutes. Show the time it ends.

Mark the correct answer.

5.

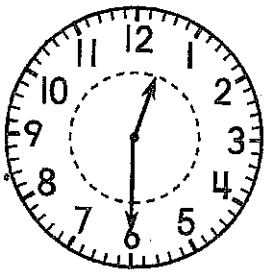

What time is it?

- ◯ 11:30
- ◯ 12:00
- ◯ 12:30
- ◯ 1:30

6.

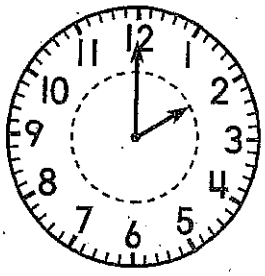

What time will it be in half an hour?

- ◯ 2:00
- ◯ 2:30
- ◯ 3:00
- ◯ not here

Harcourt Brace School Publishers

Name _____

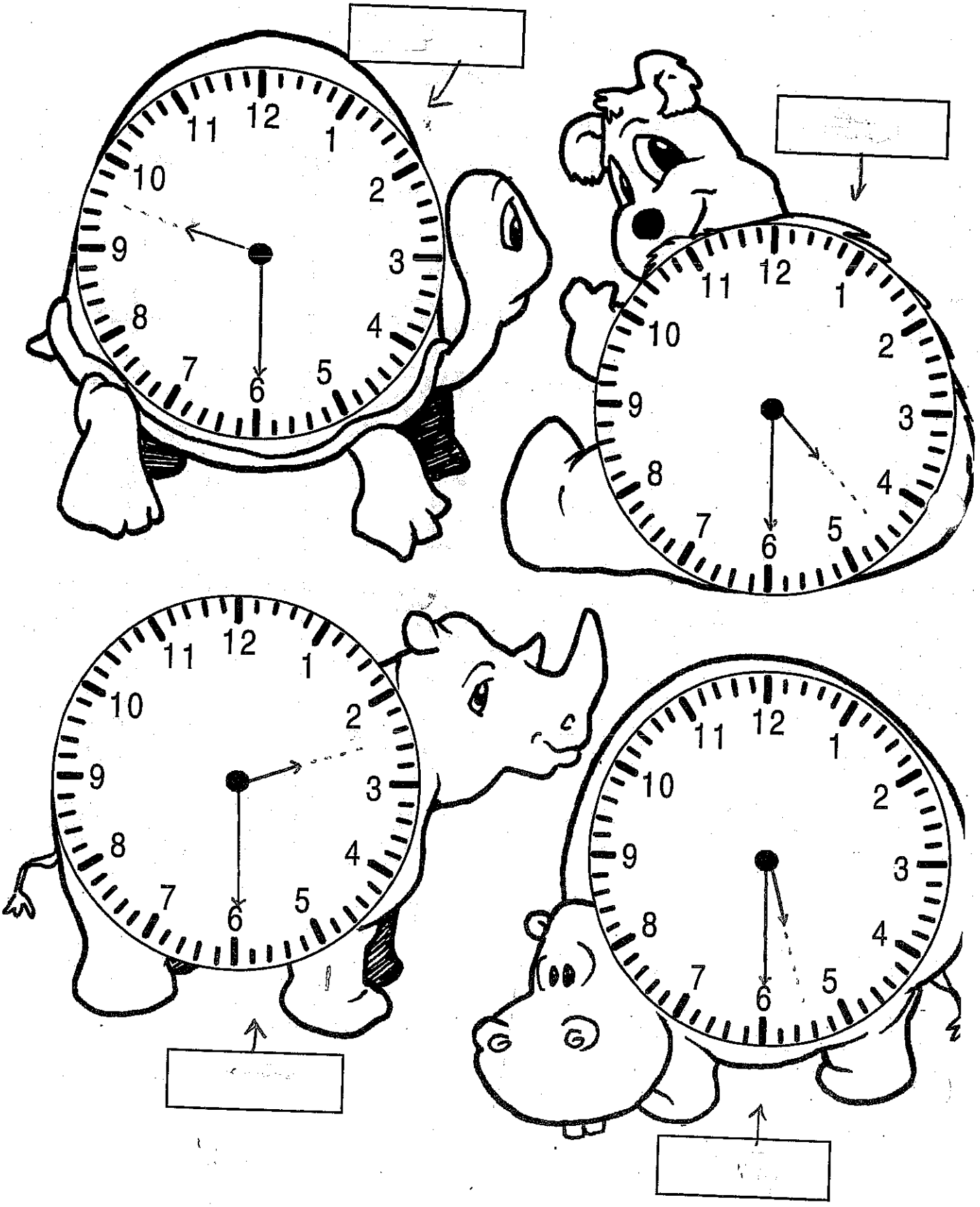

Name_____ Date_____

Draw the Hands on the Clock

1.

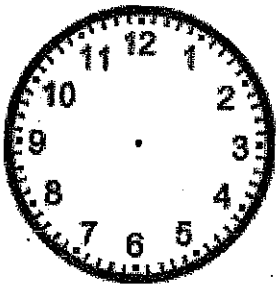

6:30

2.

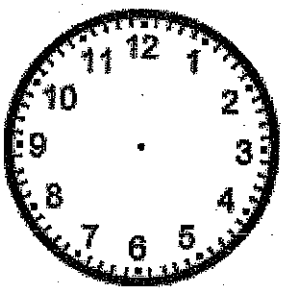

Half past 2

3.

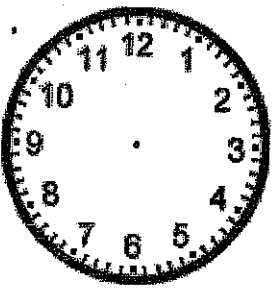

11:30

4.

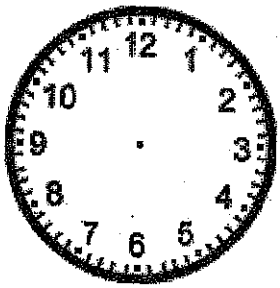

Half past 3

5.

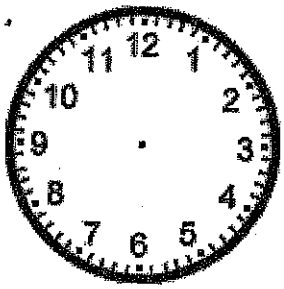

2:30

6.

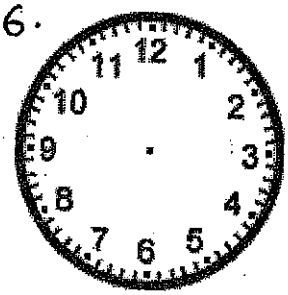

Half past 12.

7.

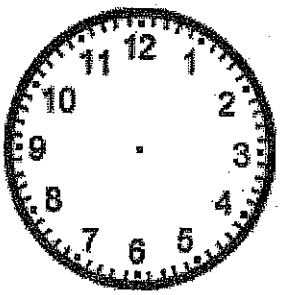

9:30

8.

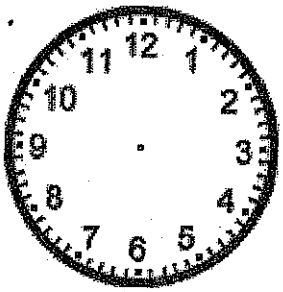

8:30

9.

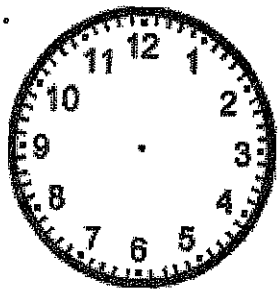

4:30

(FW)

Name _____ Date _____

Half-Hour

Look at the clock and write the time.

1. 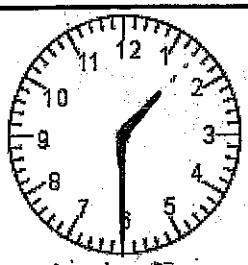 1 : 30	2. 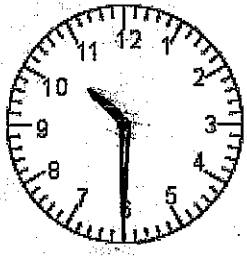 ___ : ___	3. 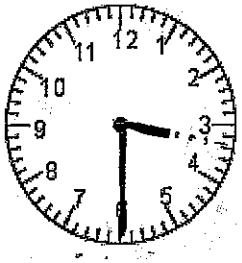 ___ : ___
4. 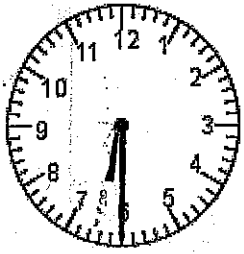 ___ : ___	5. 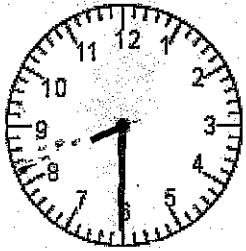 ___ : ___	6. 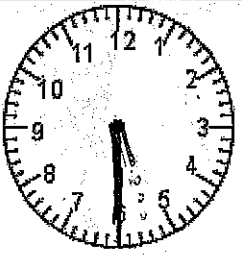 ___ : ___
7. 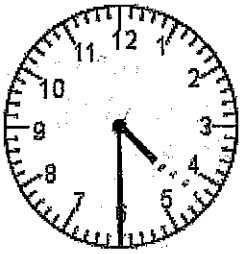 ___ : ___	8. 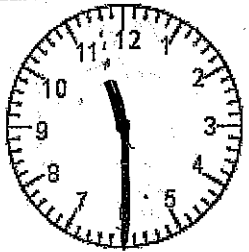 ___ : ___	9. 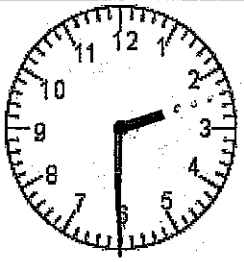 ___ : ___
10. 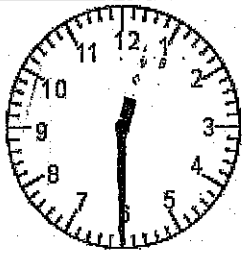 ___ : ___	11. 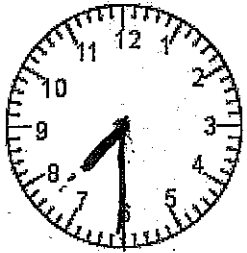 ___ : ___	12. 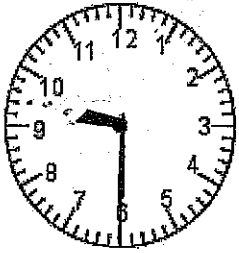 ___ : ___

Time to the Half Hour

Draw the hands to show the time

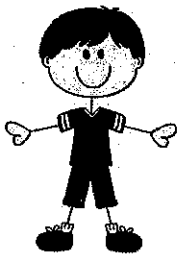

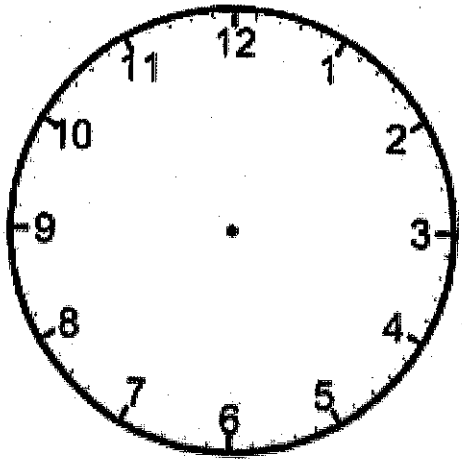

3:30

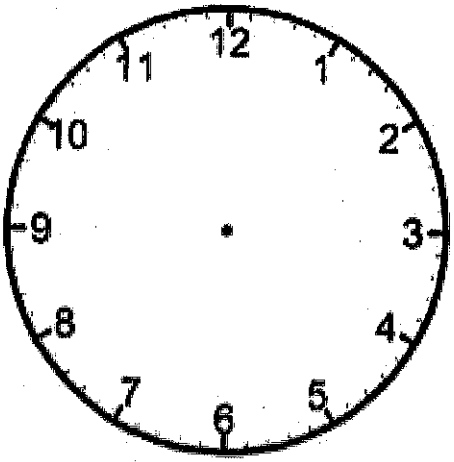

10:30

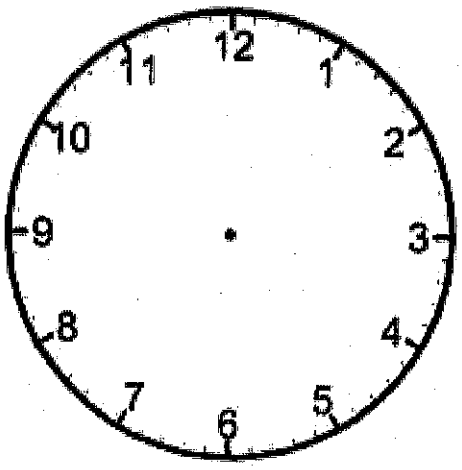

7:30

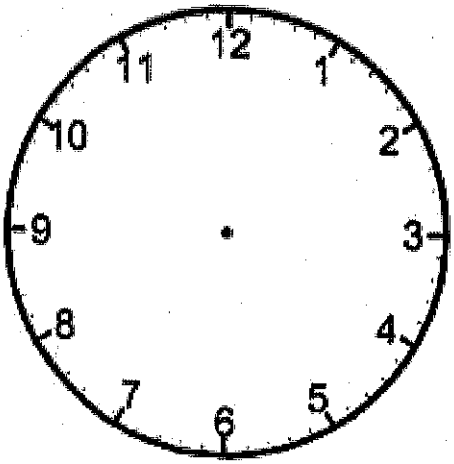

9:30

Time

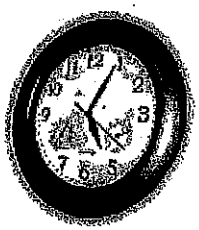

Name:_____

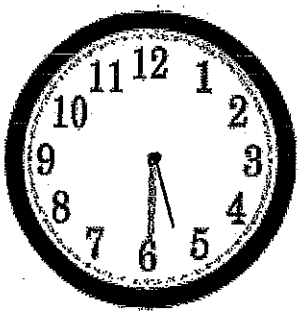 5:30	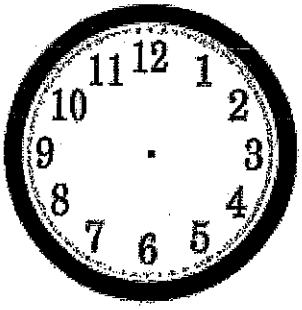 8:30	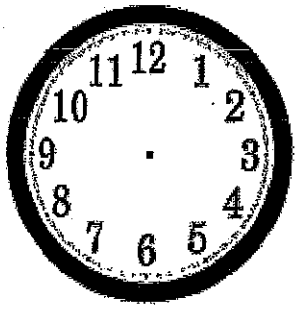 9:00
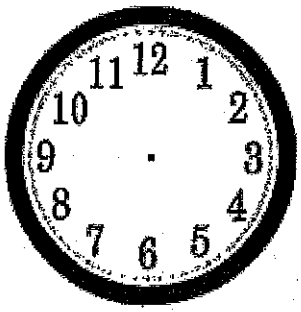 11:30	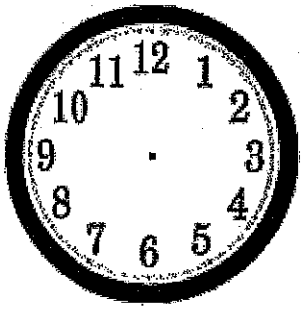 1:00	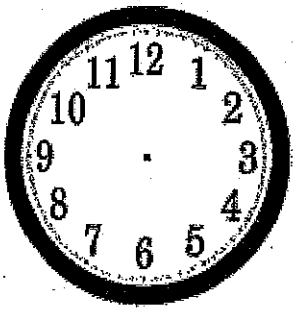 4:30
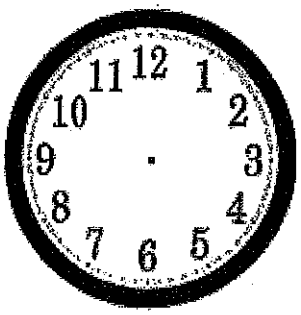 2:30	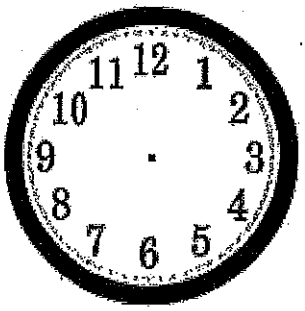 12:00	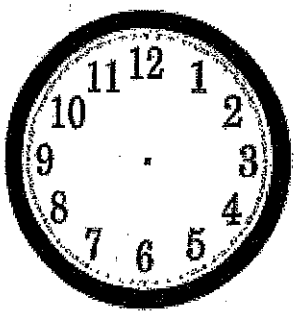 10:00

Clock Worksheet

Draw the hands on the clock.

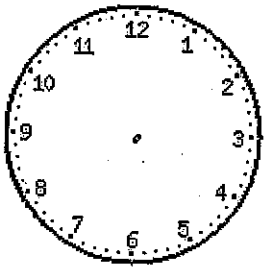

6:30

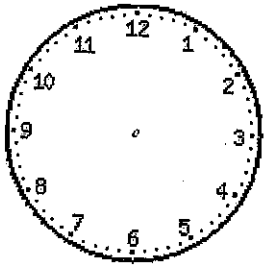

3:00

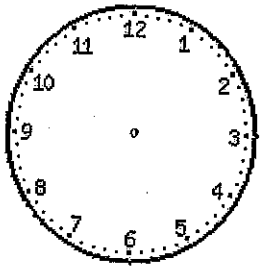

9:00

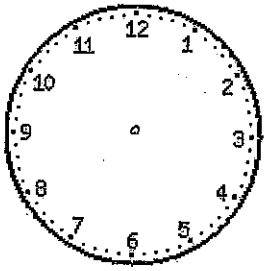

4:30

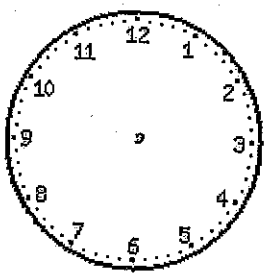

1:30

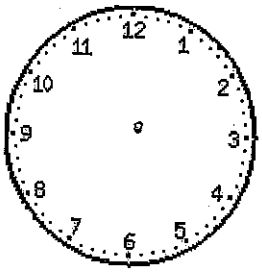

5:30

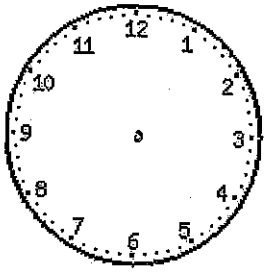

6:00

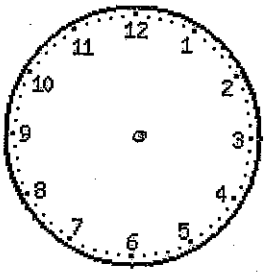

2:00

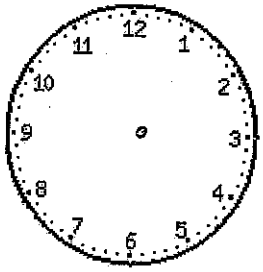

10:30

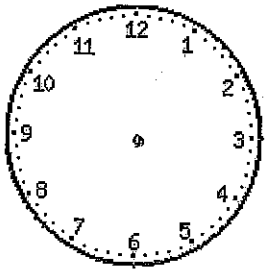

2:30

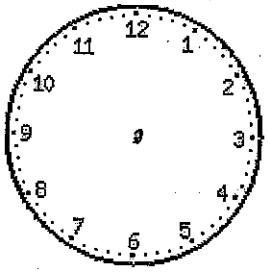

3:30

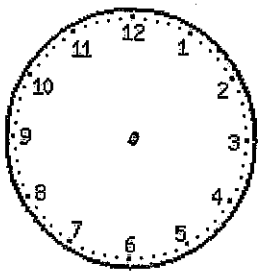

11:00

Name _____ Date _____

What Time is it?

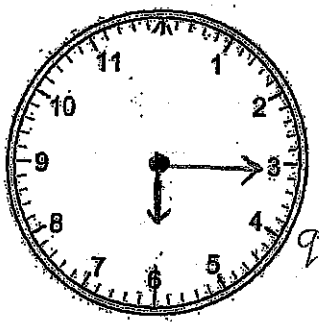

quarter past ___

___ : ___

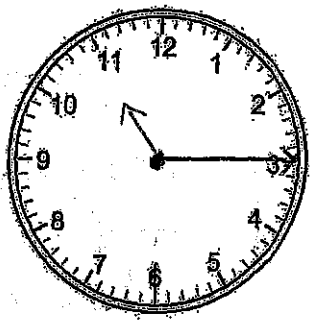

quarter past ___

___ : ___

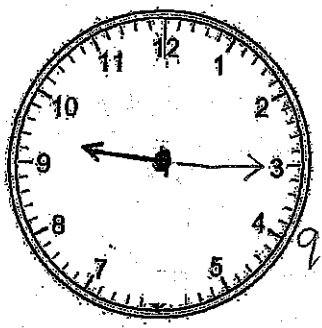

quarter past ___

___ : ___

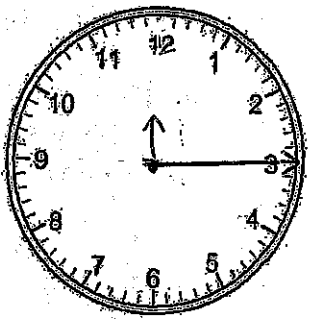

quarter past ___

___ : ___

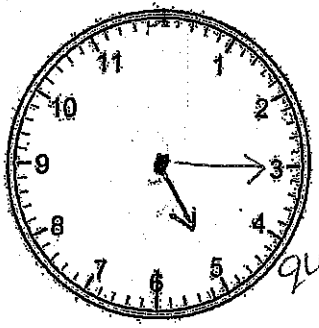

quarter past ___

___ : ___

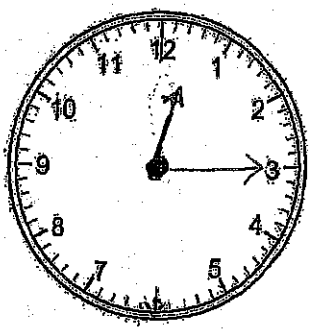

quarter past ___

___ : ___

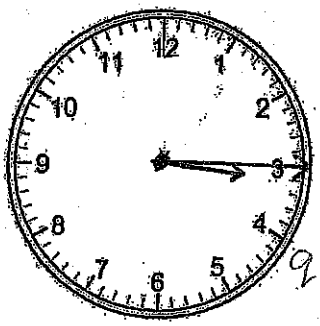

quarter past ___

___ : ___

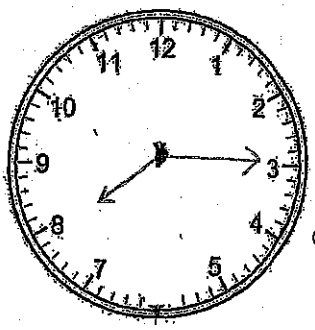

quarter past ___

___ : ___

Name _____

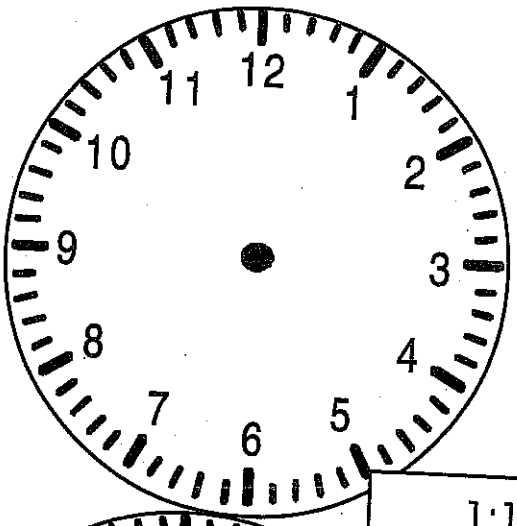

Draw the hands.

1:15

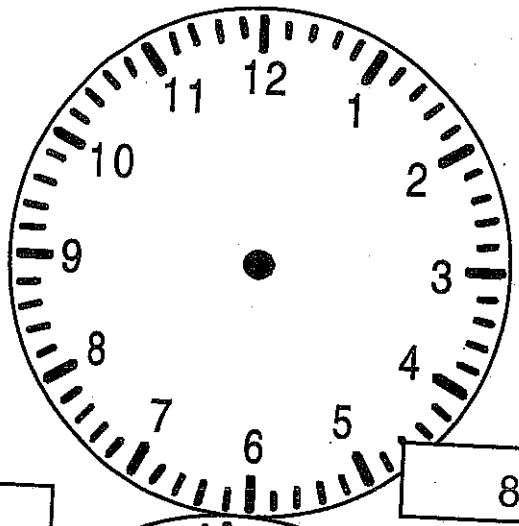

8:15

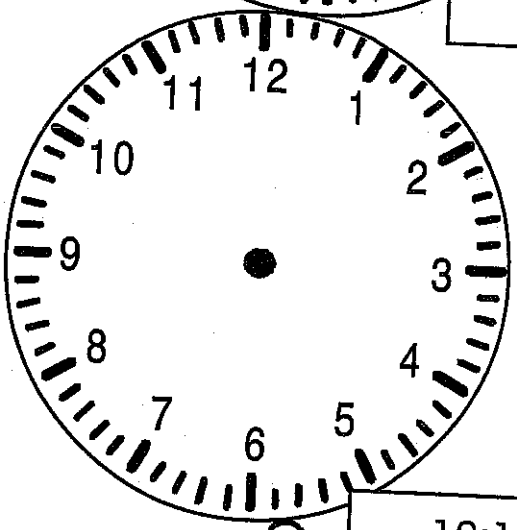

12:15

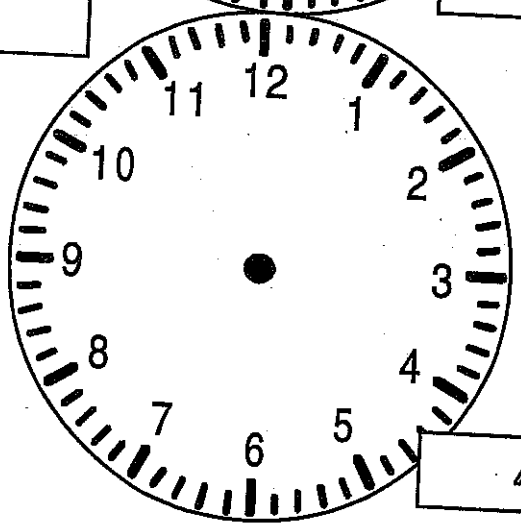

4:15

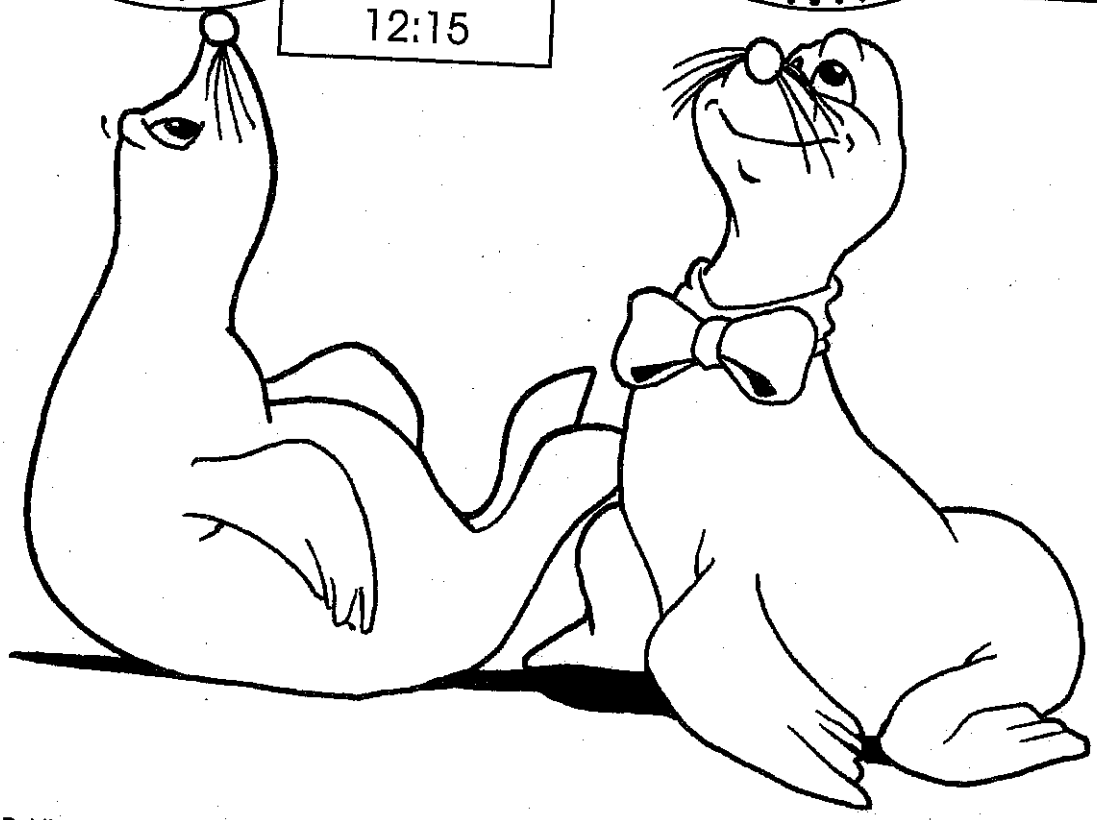

©Remedia Publications

HW

Name: _____ **Date:** _____

A. Tell the time.

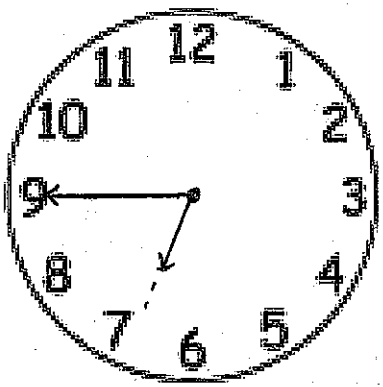

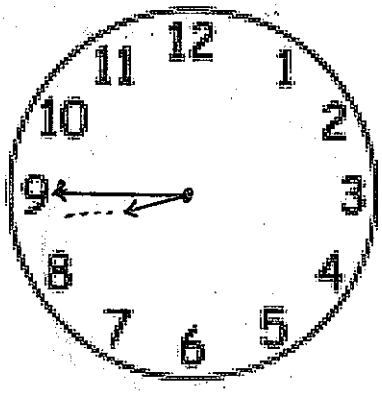

quarter to ____

____ : ____

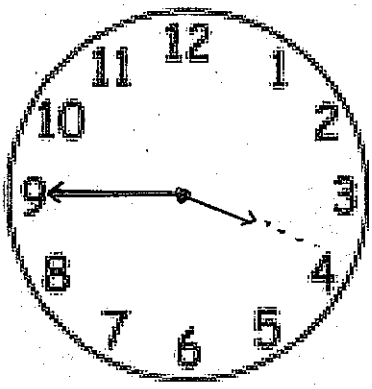

quarter to ____

____ : ____

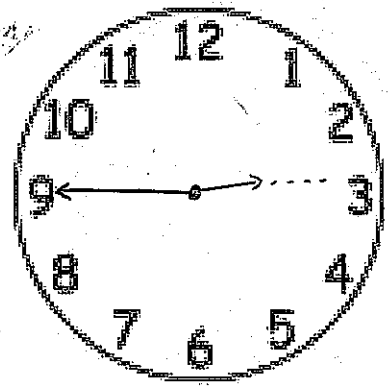

quarter to ____

____ : ____

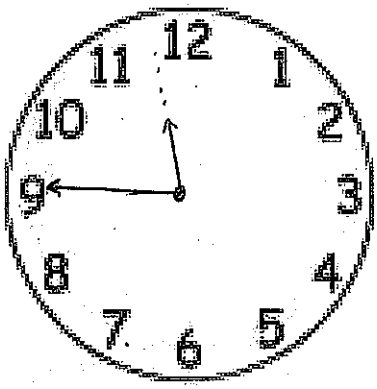

quarter to ____

____ : ____

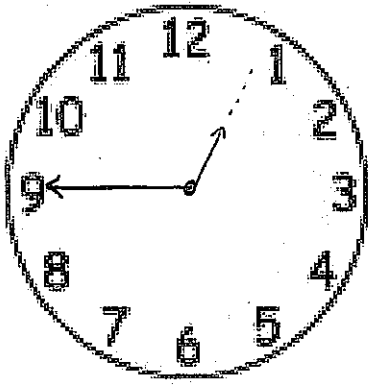

quarter to ____

____ : ____

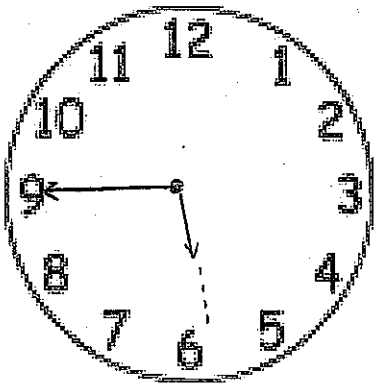

quarter to ____

____ : ____

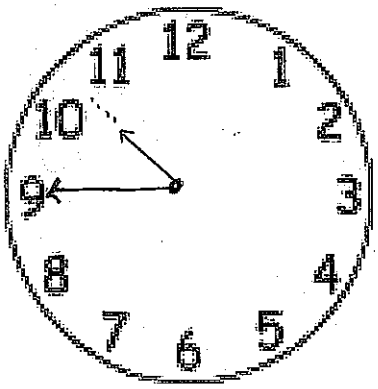

quarter to ____

____ : ____

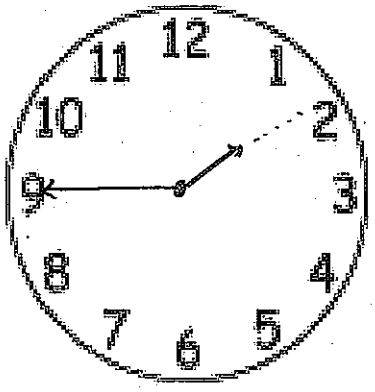

quarter to ____

____ : ____

quarter to ____

____ : ____

Name _____

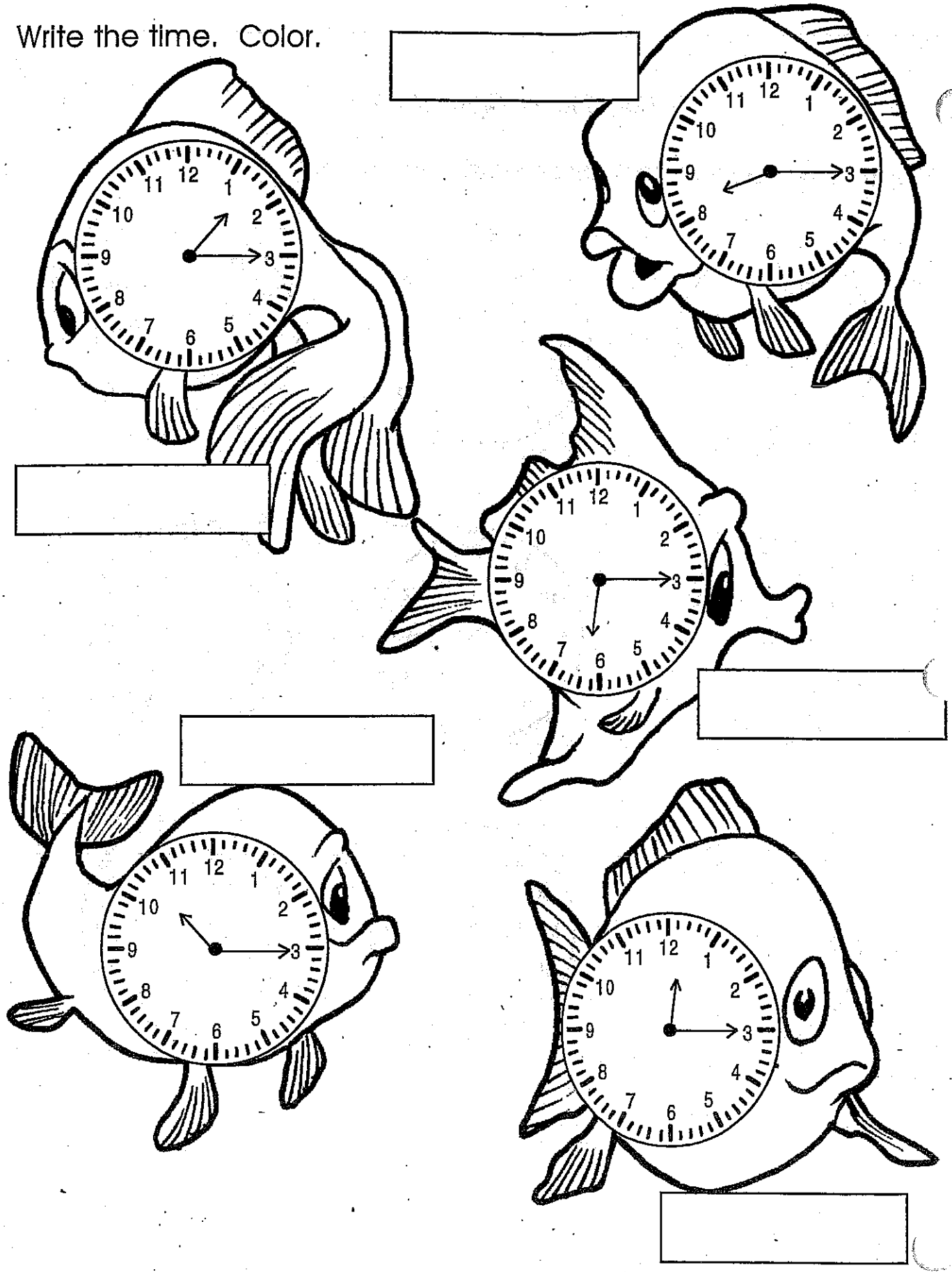

Write the time. Color.

Name: _____ Date: _____

Telling Time: Quarter past/to

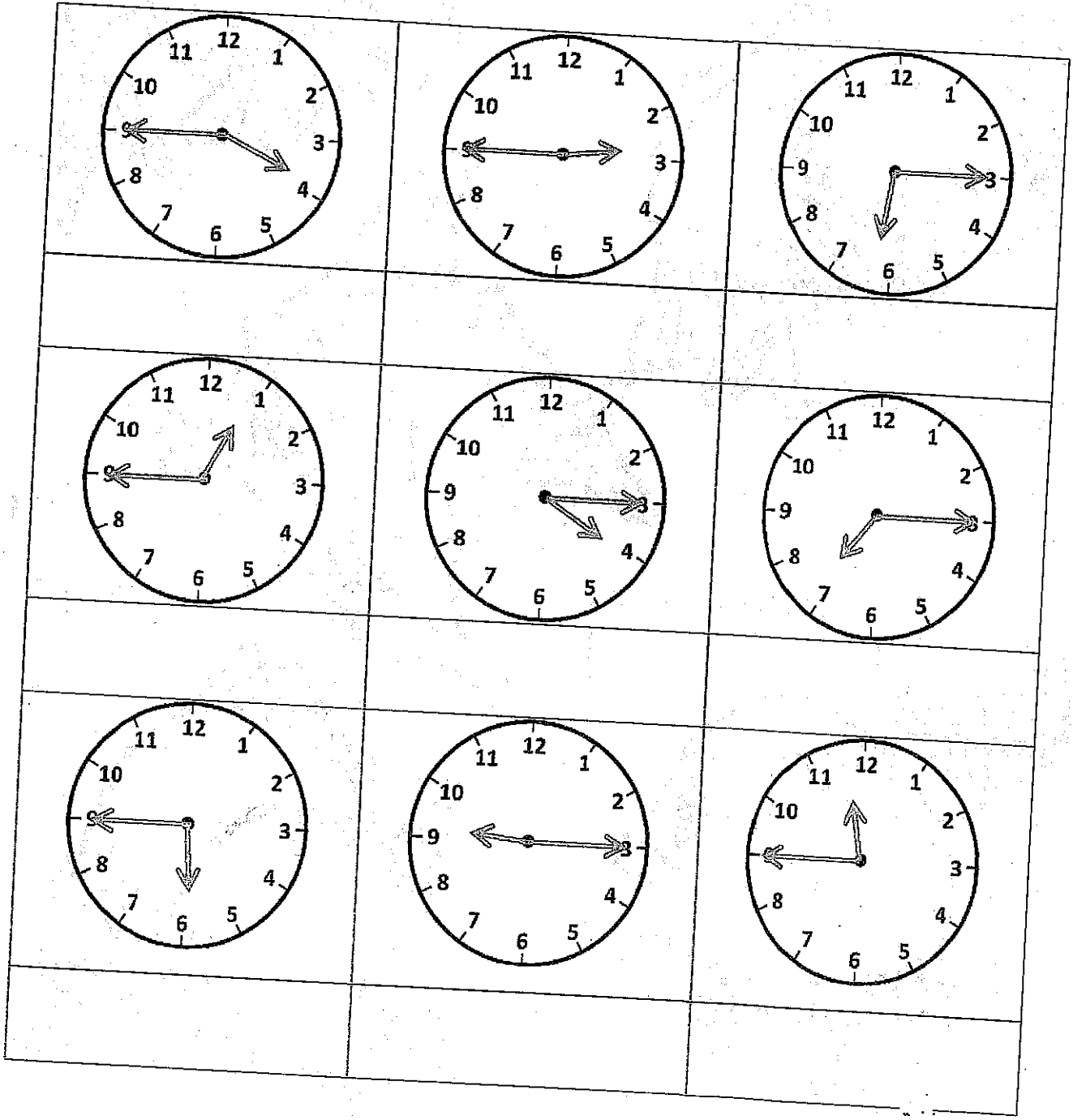

Write the correct time underneath each clock.

Name _____ Date _____

Time

Write the time.

1. 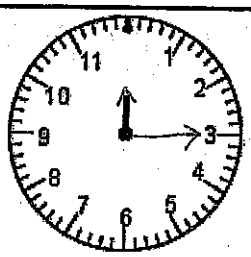 ___ : ___ quarter past ___	2. 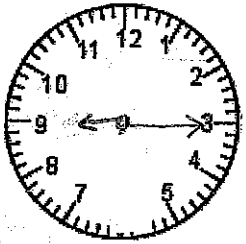 ___ : ___ quarter past ___	3. 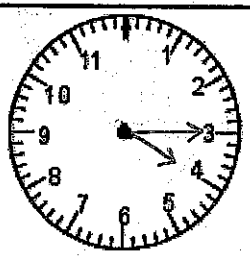 ___ : ___ quarter past ___
4. 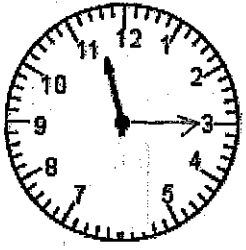 ___ : ___ quarter past ___	5. 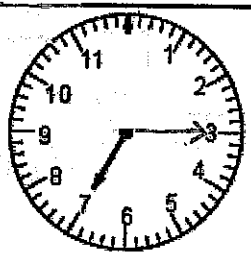 ___ : ___ quarter past ___	6. 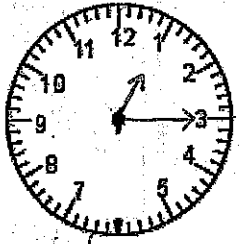 quarter past ___ ___ : ___
7. 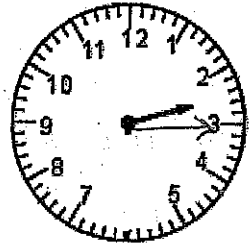 ___ : ___ quarter past ___	8. 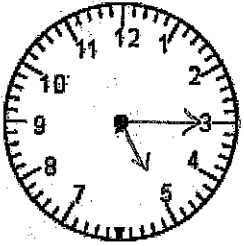 ___ : ___ quarter past ___	9. 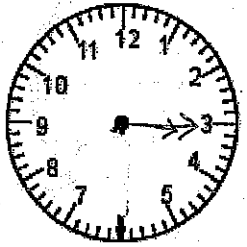 ___ : ___ quarter past ___
10. 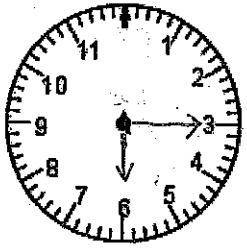 ___ : ___ quarter past ___	11. 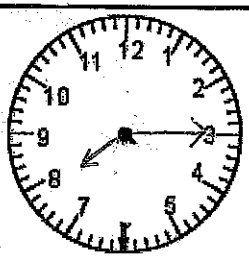 ___ : ___ quarter past ___	12. 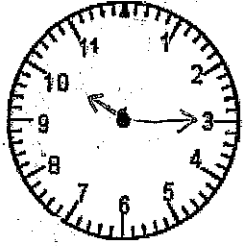 ___ : ___ quarter past ___

Name: _____

Telling TIME to the Quarter Hour

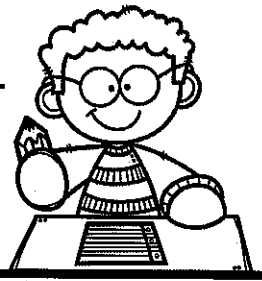

Write the correct time in the box.

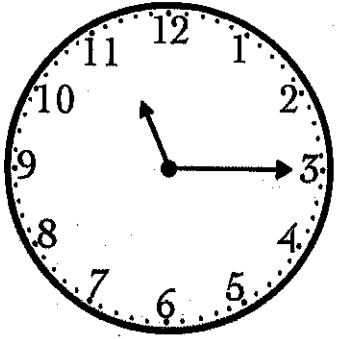

:

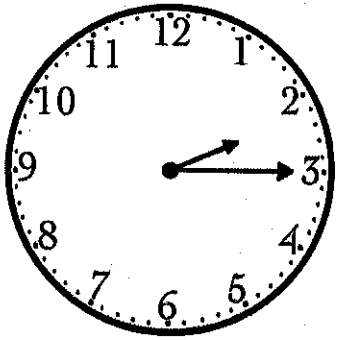

:

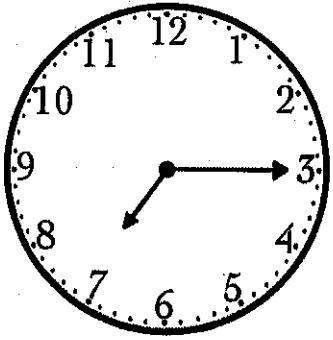

:

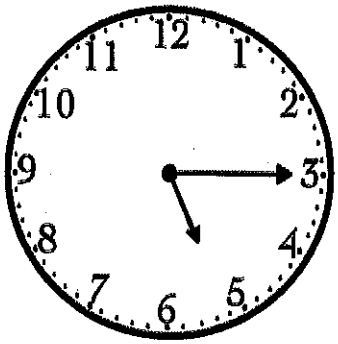

:

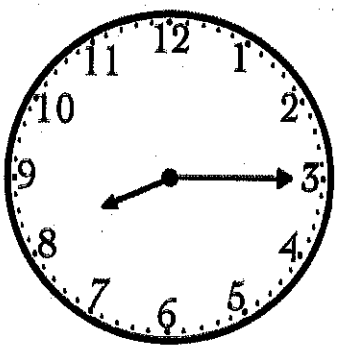

:

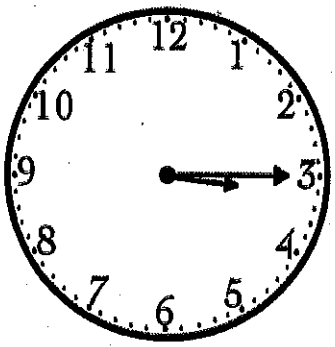

:

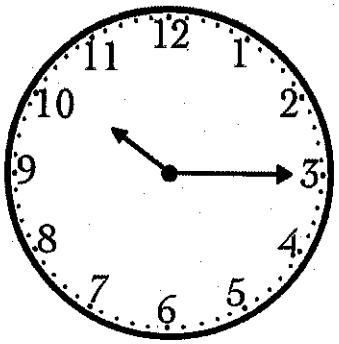

:

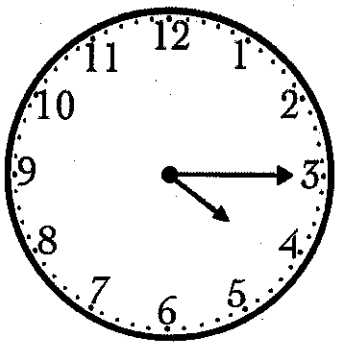

:

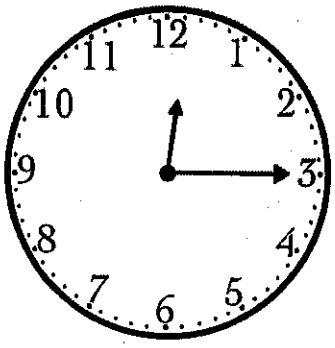

:

Resource created by Benzel's Beginnings

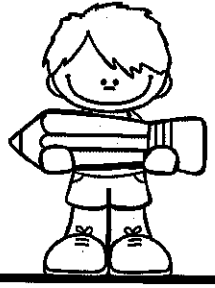

Name: _____

Telling TIME to the Quarter Hour

Write the correct time in the box.

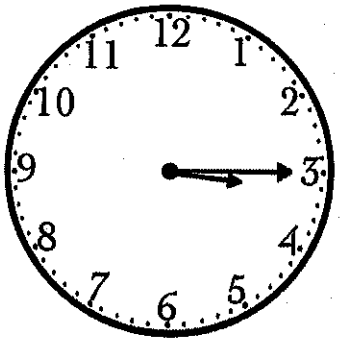

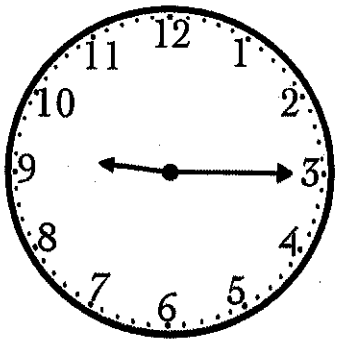

:

:

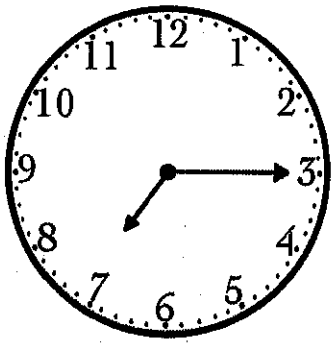

:

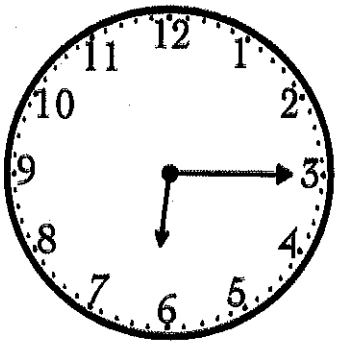

:

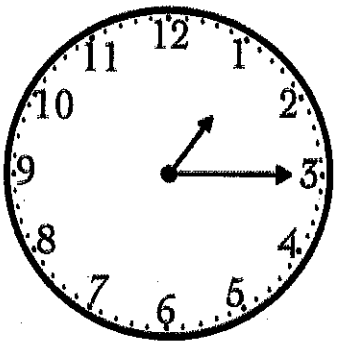

:

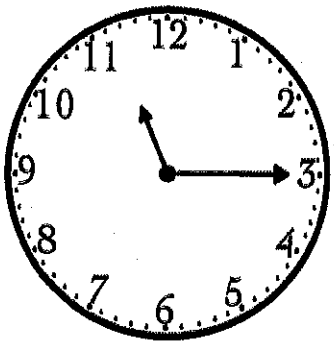

:

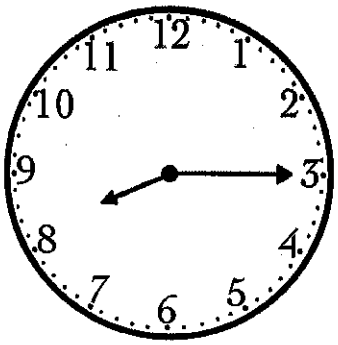

:

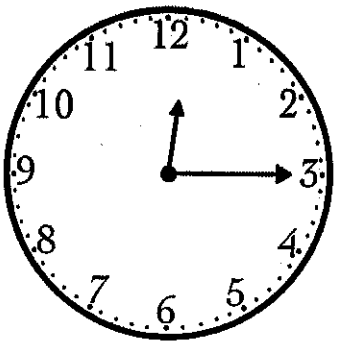

:

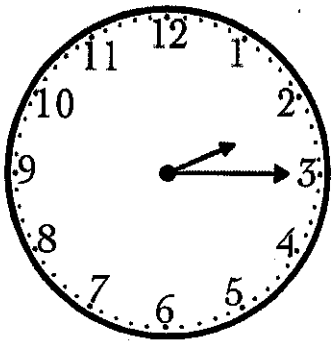

:

Resource created by Benzel's Beginnings